Dot to Dot Star Constellations Challenge

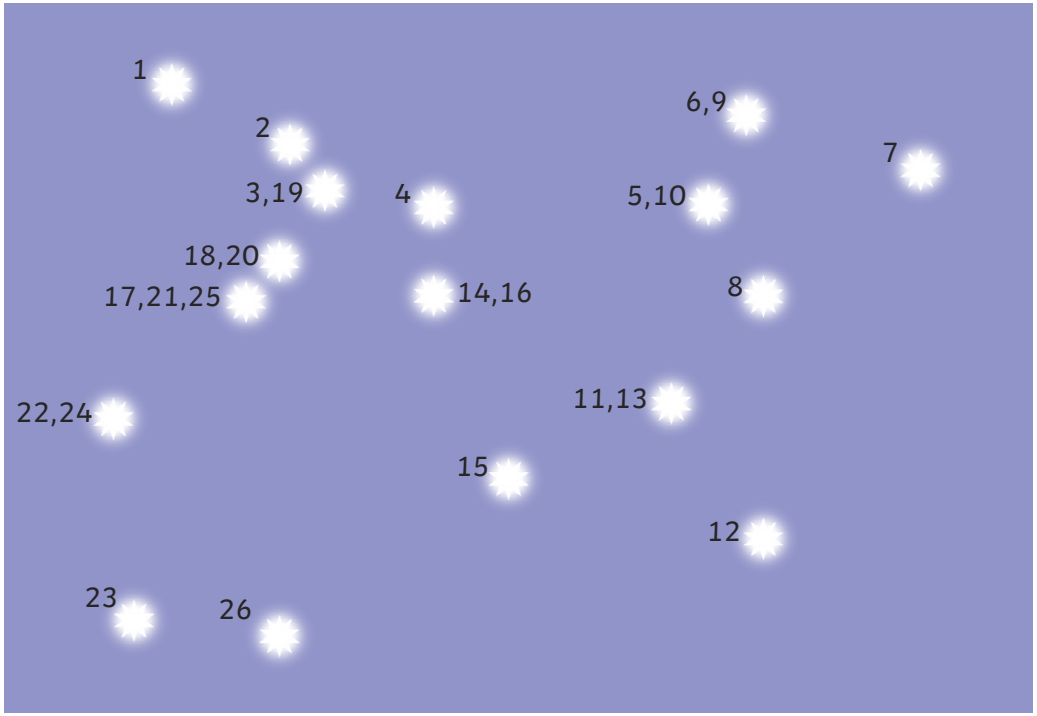

Can you join the stars together using straight lines to form a constellation? Use the numbers to help you.

Can you write the name of the constellation in the box provided?

Can you read the name of that constellation?

Can you circle the correct constellation?

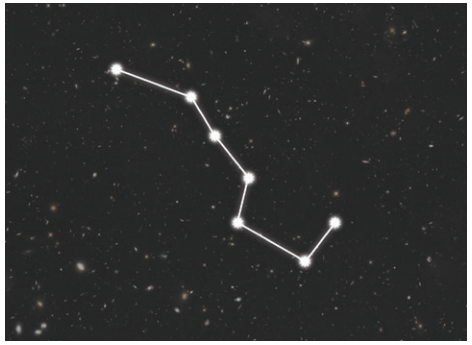

The Plough

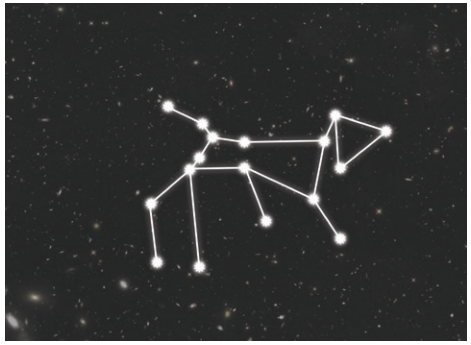

Canis Major

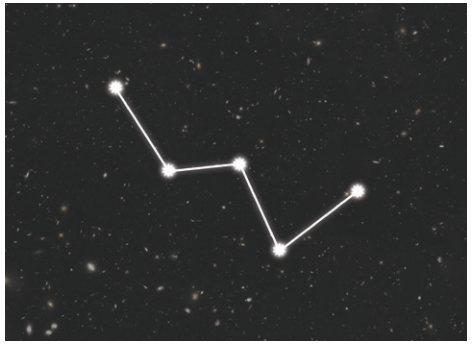

Cassiopeia

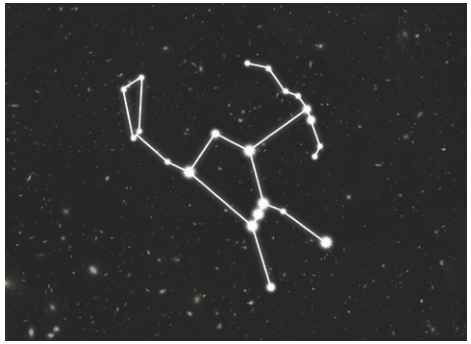

Orion

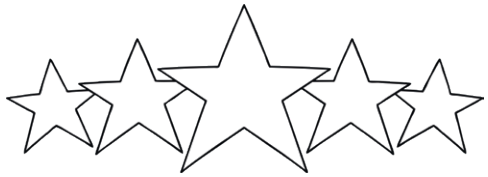

visit twinkl.com

Dot to Dot Star Constellations Challenge

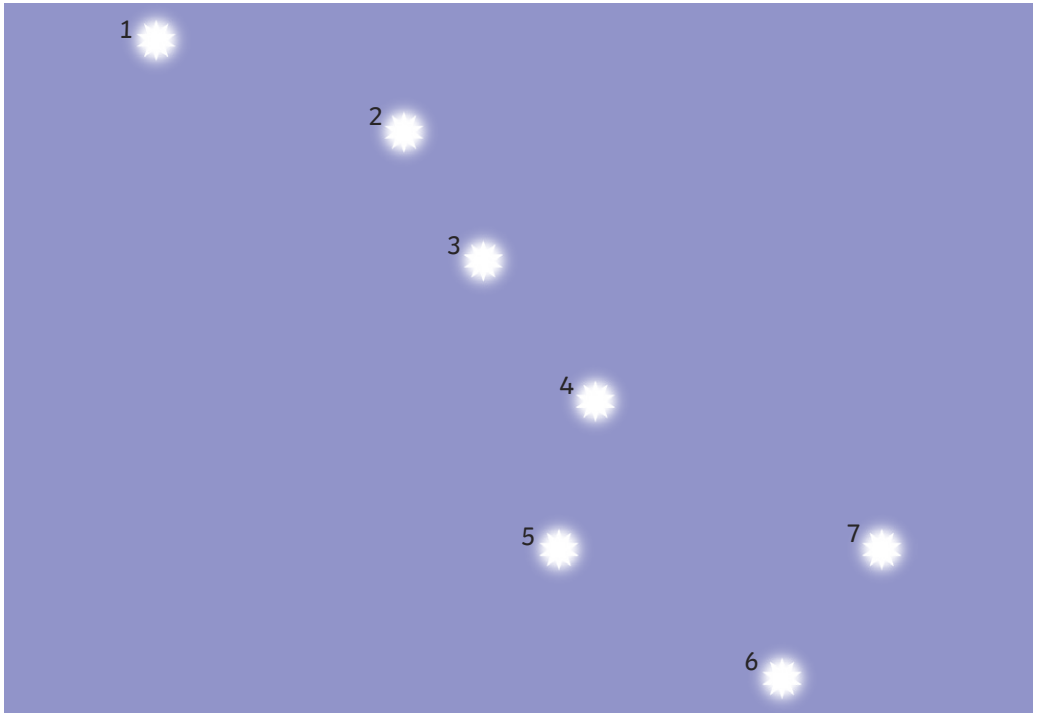

Can you join the stars together using straight lines to form a constellation? Use the numbers to help you.

Can you write the name of the constellation in the box provided?

Can you read the name of that constellation?

Can you circle the correct constellation?

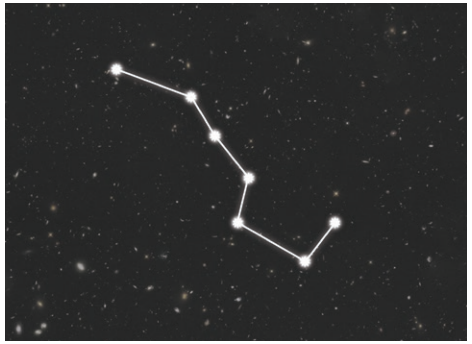

The Plough

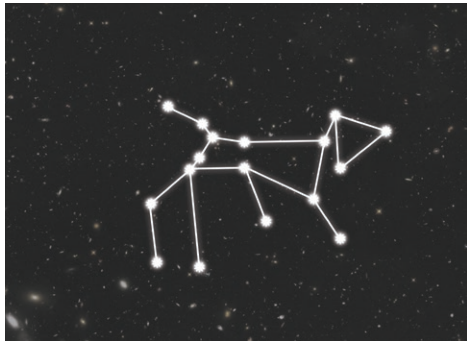

Canis Major

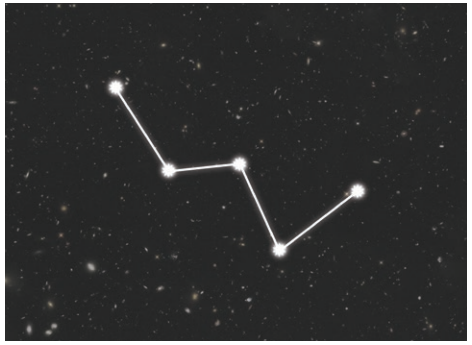

Cassiopeia

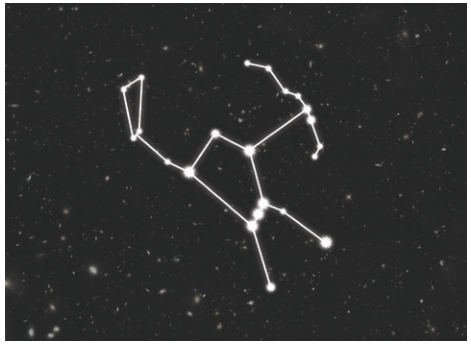

Orion

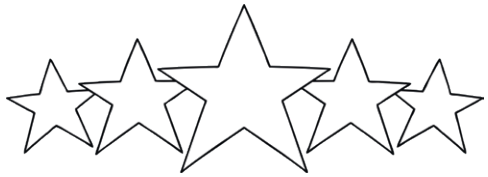

visit twinkl.com

Dot to Dot Star Constellations Challenge

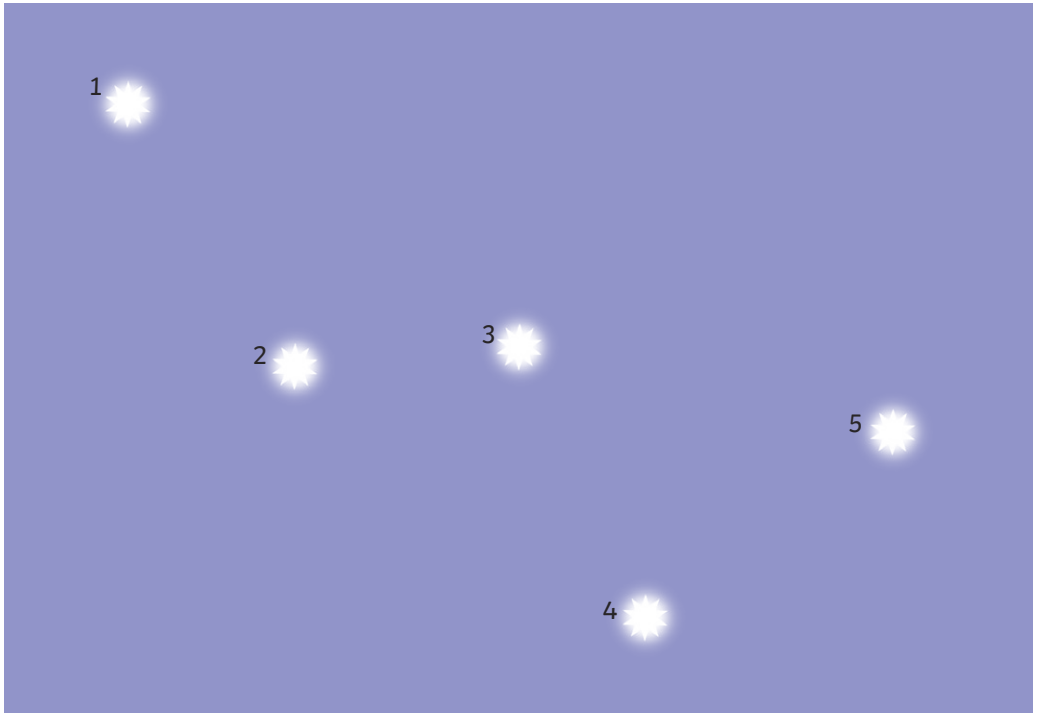

Can you join the stars together using straight lines to form a constellation? Use the numbers to help you.

Can you write the name of the constellation in the box provided?

Can you read the name of that constellation?

Can you circle the correct constellation?

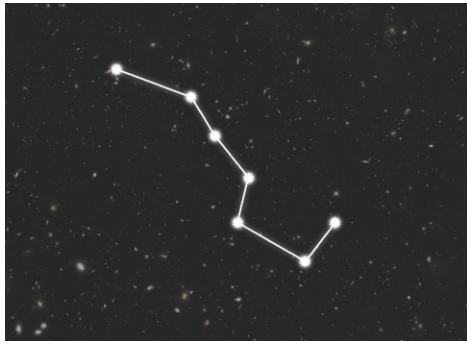

The Plough

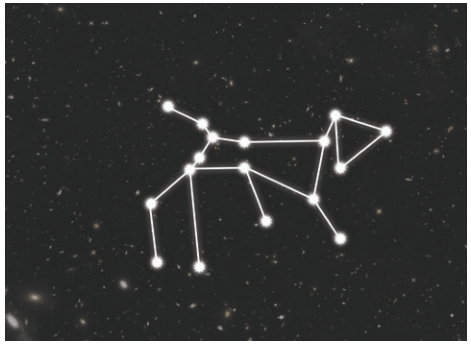

Canis Major

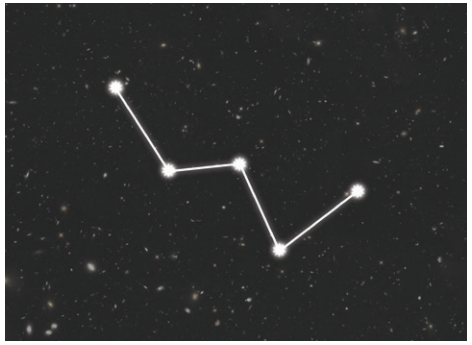

Cassiopeia

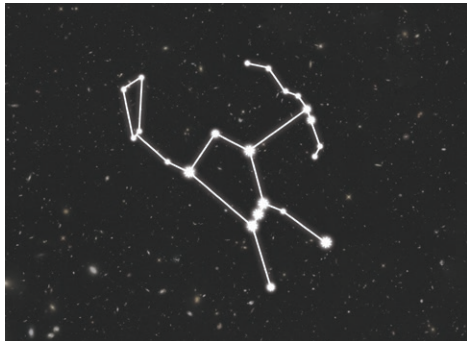

Orion

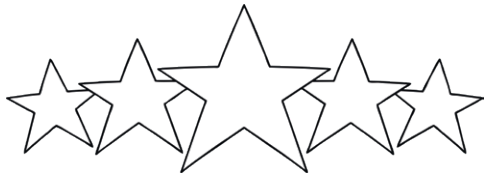

visit twinkl.com

Dot to Dot Star Constellations Challenge

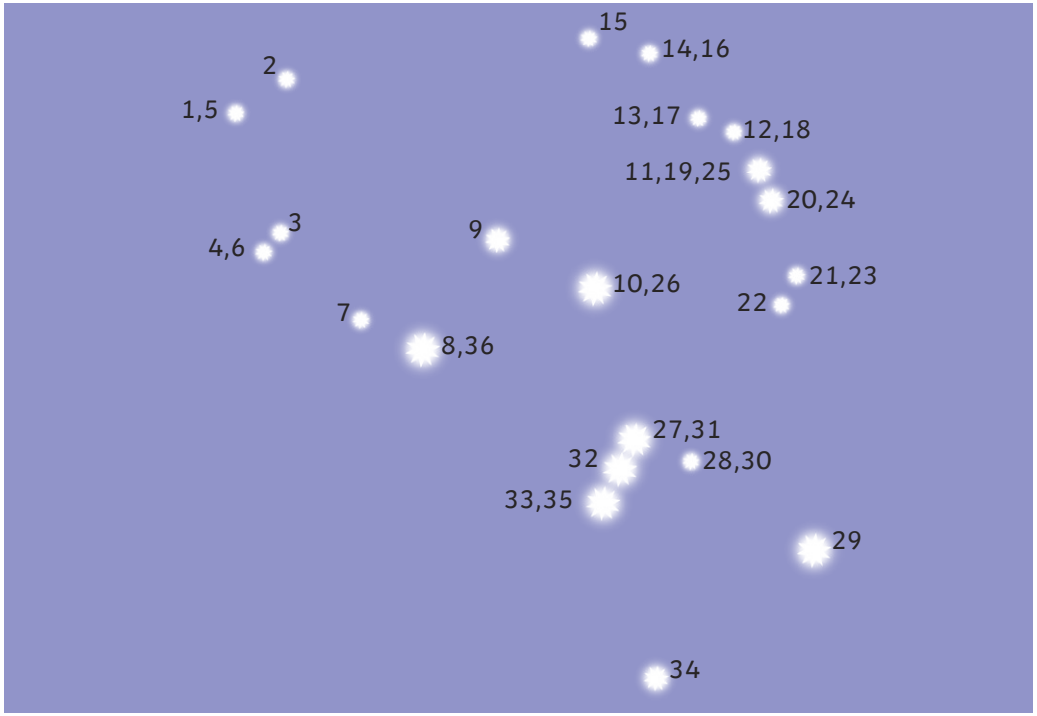

Can you join the stars together using straight lines to form a constellation? Use the numbers to help you.

Can you write the name of the constellation in the box provided?

Can you read the name of that constellation?

Can you circle the correct constellation?

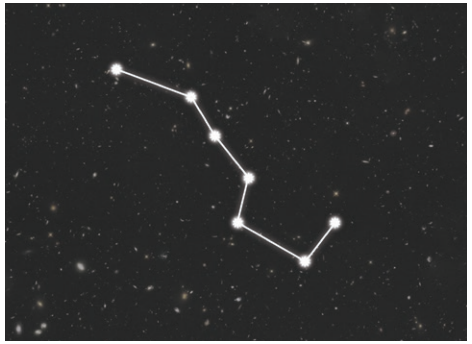

The Plough

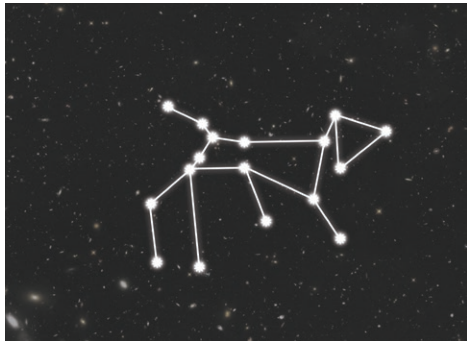

Canis Major

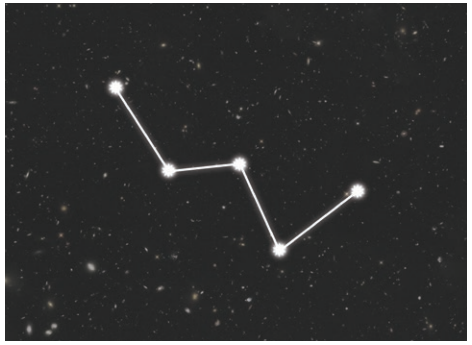

Cassiopeia

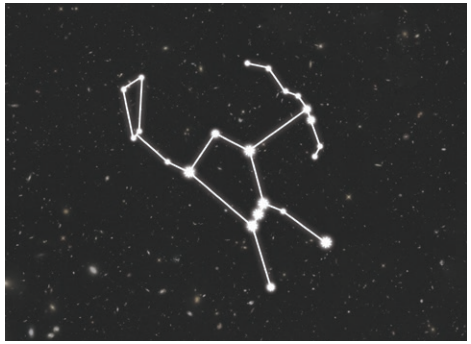

Orion

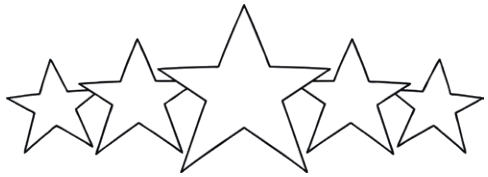

visit twinkl.com

Dot to Dot Star Constellations Challenge

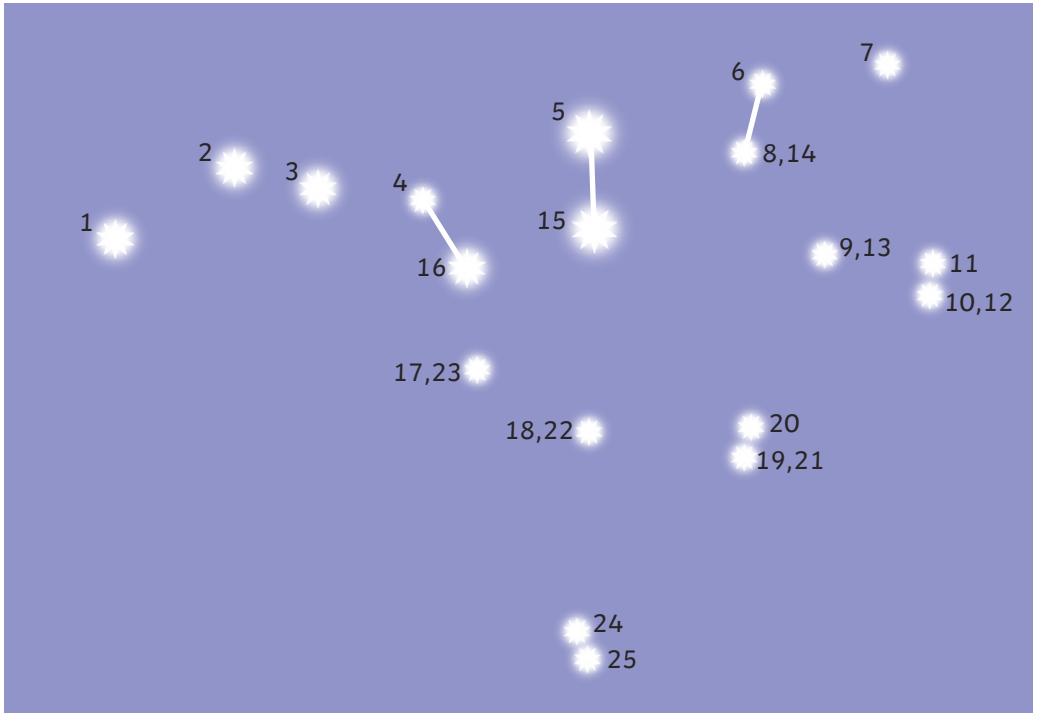

Can you join the stars together using straight lines to form a constellation? Use the numbers to help you.

Can you write the name of the constellation in the box provided?

Can you read the name of that constellation?

Can you circle the correct constellation?

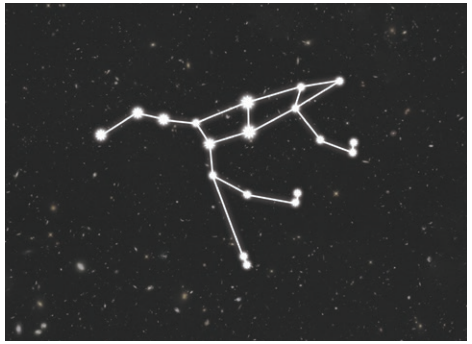

Ursa Major

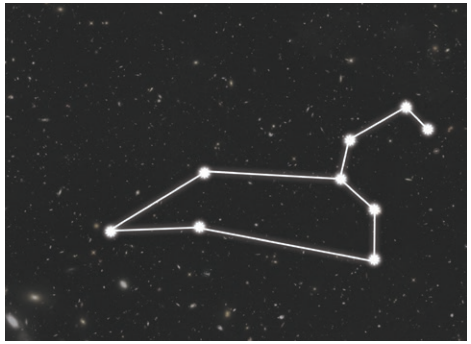

Leo

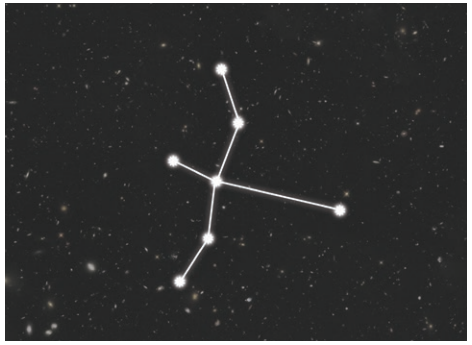

Cygnus

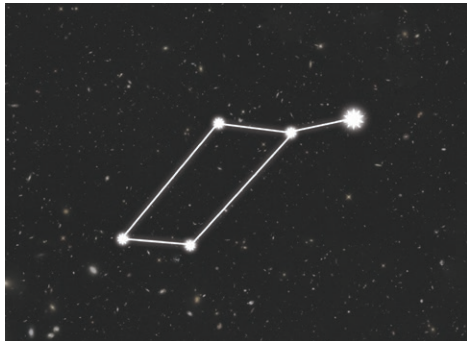

Lyra

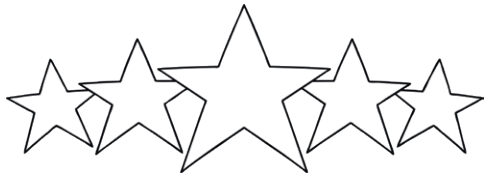

visit twinkl.com

Dot to Dot Star Constellations Challenge

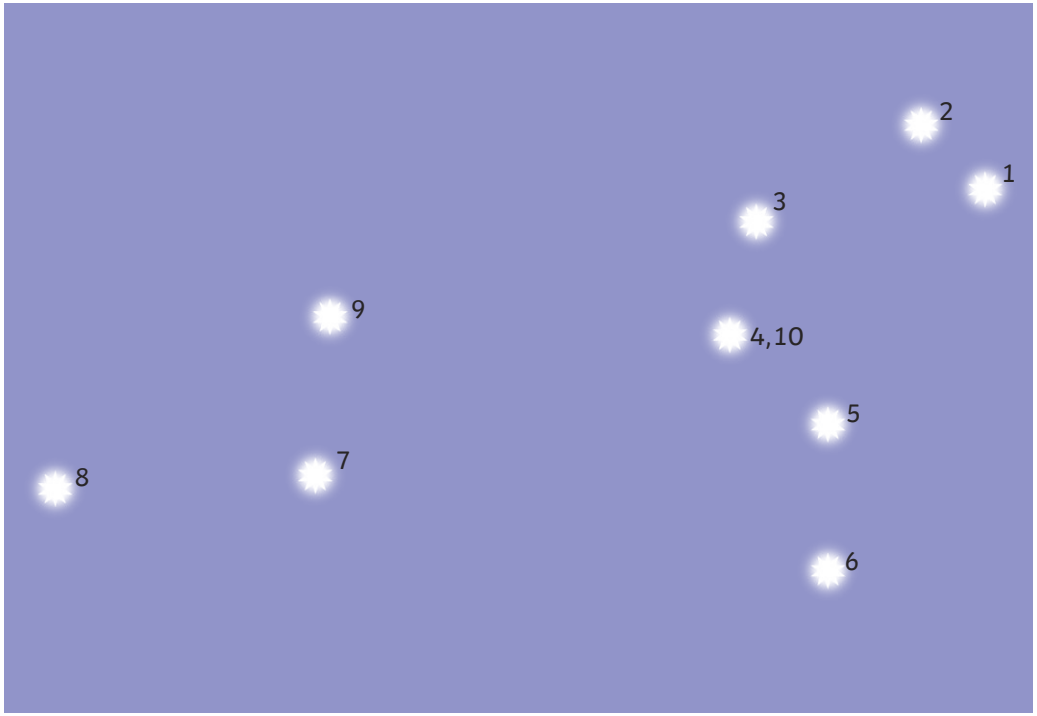

Can you join the stars together using straight lines to form a constellation? Use the numbers to help you.

Can you write the name of the constellation in the box provided?

Can you read the name of that constellation?

Can you circle the correct constellation?

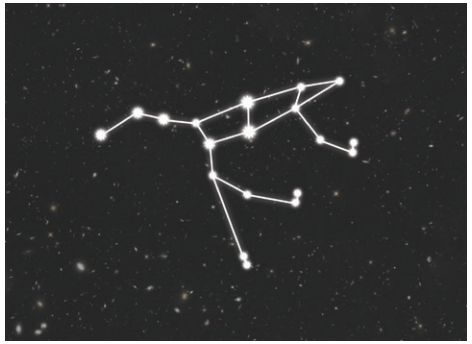

Ursa Major

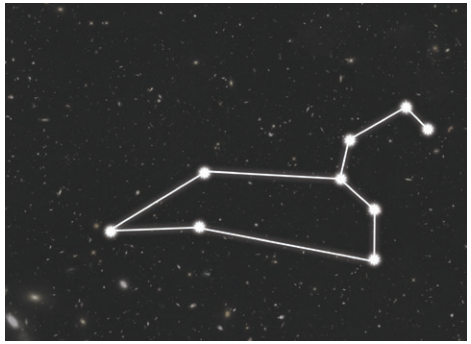

Leo

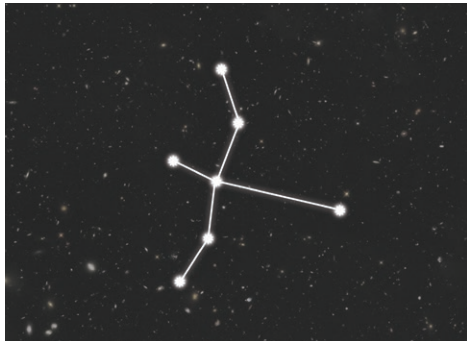

Cygnus

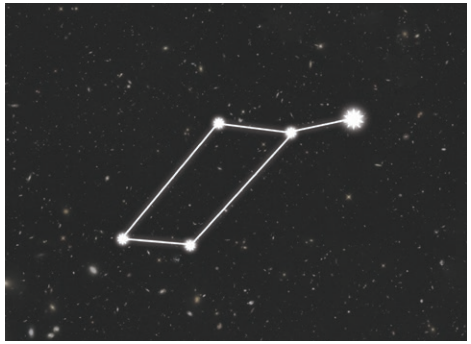

Lyra

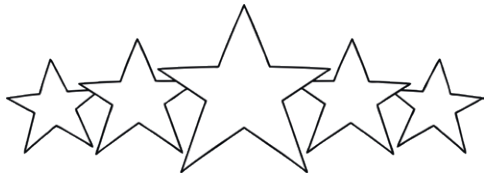

visit twinkl.com

Dot to Dot Star Constellations Challenge

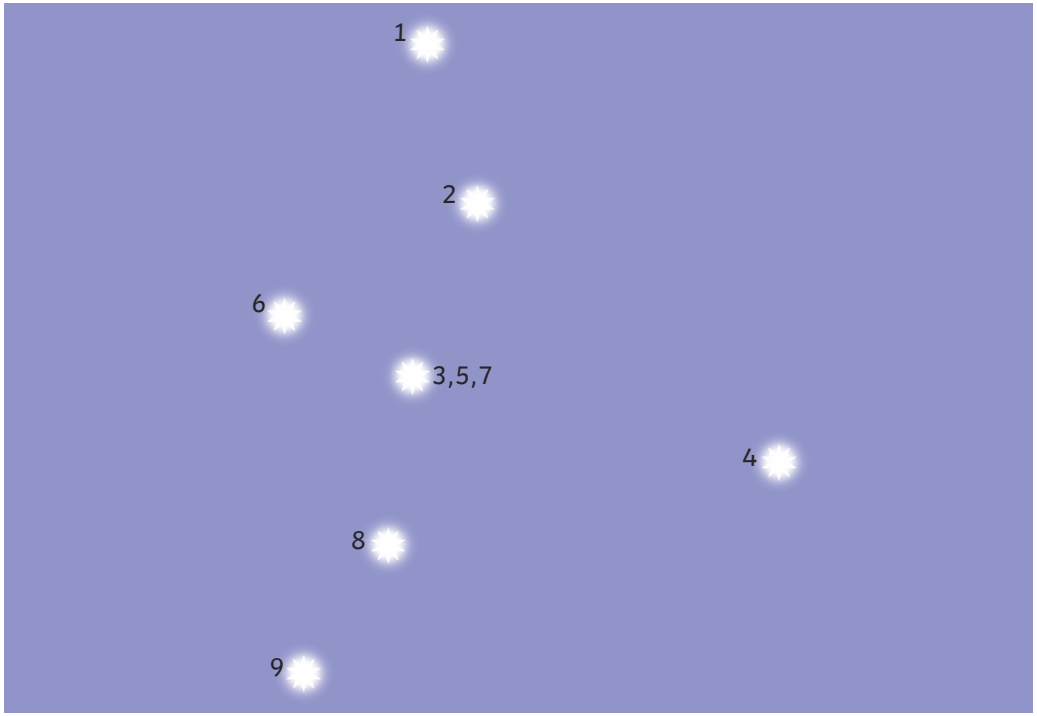

Can you join the stars together using straight lines to form a constellation? Use the numbers to help you.

Can you write the name of the constellation in the box provided?

Can you read the name of that constellation?

Can you circle the correct constellation?

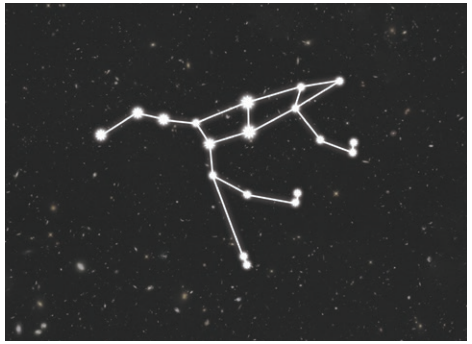

Ursa Major

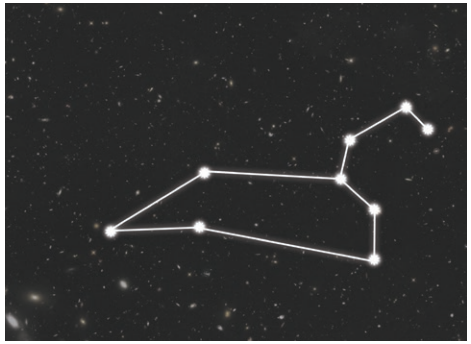

Leo

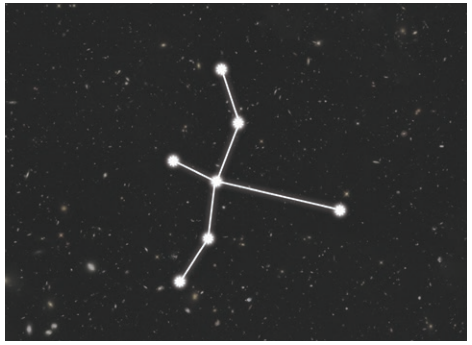

Cygnus

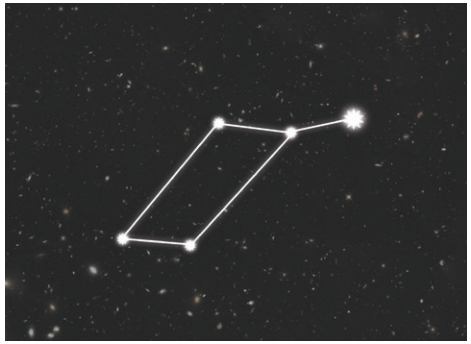

Lyra

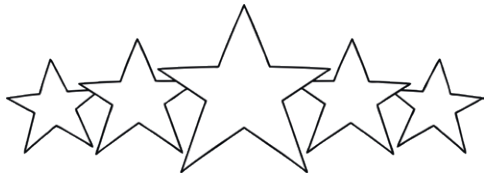

visit twinkl.com

Dot to Dot Star Constellations Challenge

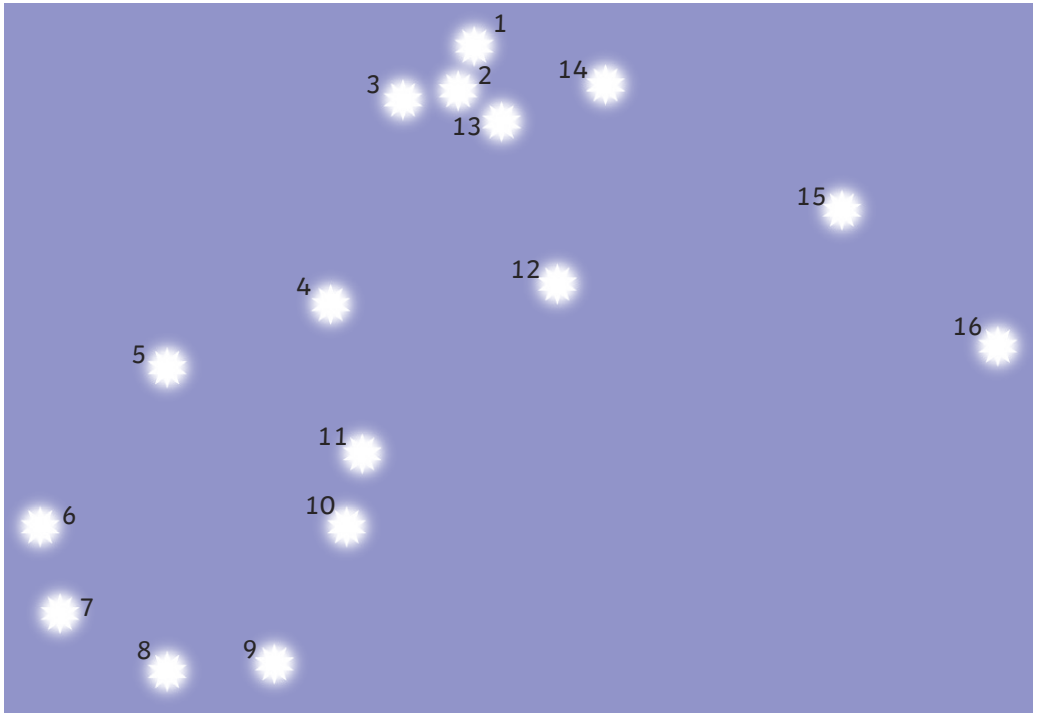

Can you join the stars together using straight lines to form a constellation? Use the numbers to help you.

Can you write the name of the constellation in the box provided?

Can you read the name of that constellation?

Can you circle the correct constellation?

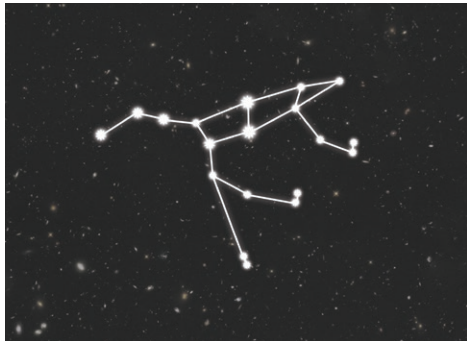

Ursa Major

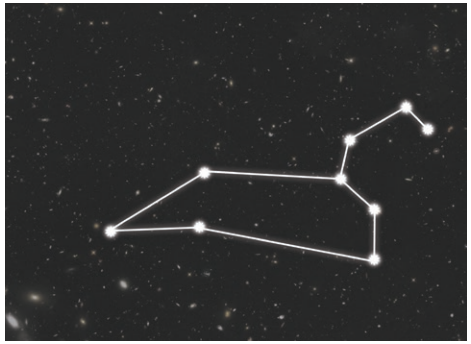

Leo

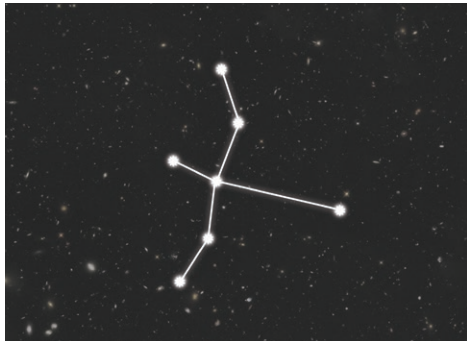

Cygnus

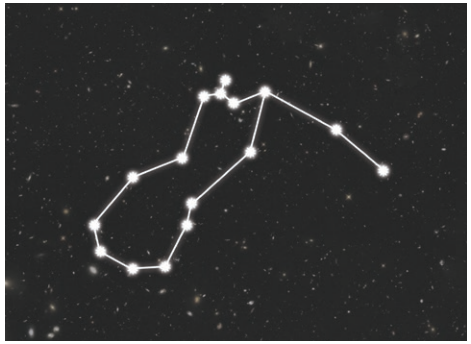

Aquarius

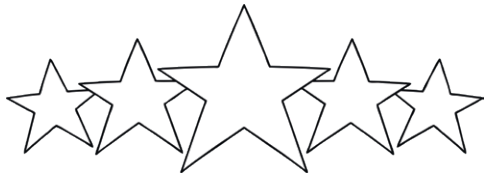

visit twinkl.com

Dot to Dot Star Constellations Challenge

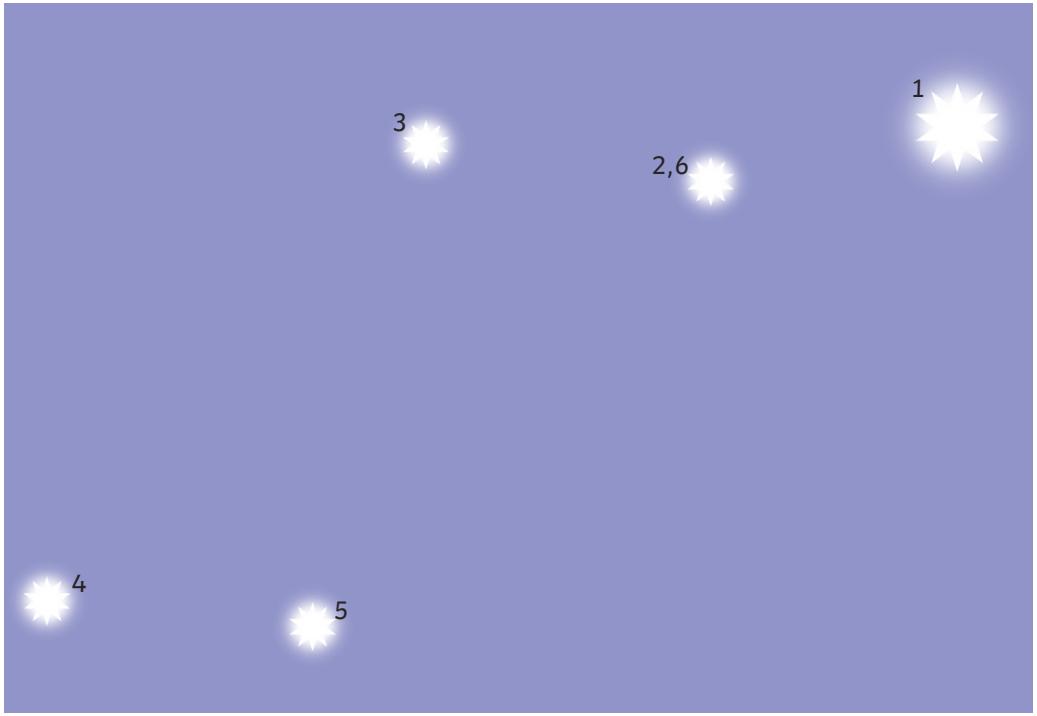

Can you join the stars together using straight lines to form a constellation? Use the numbers to help you.

Can you write the name of the constellation in the box provided?

Can you read the name of that constellation?

Can you circle the correct constellation?

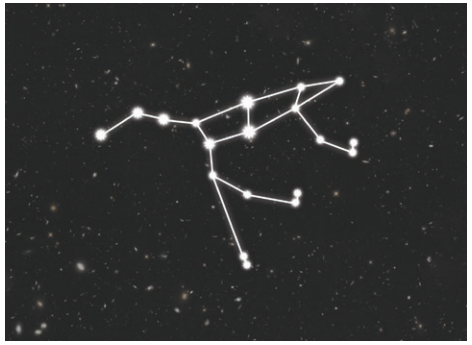

Ursa Major

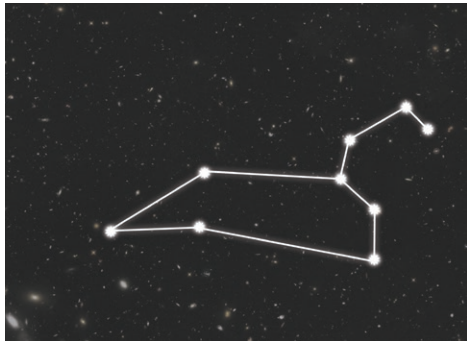

Leo

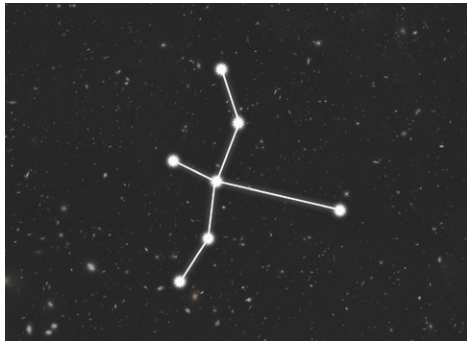

Cygnus

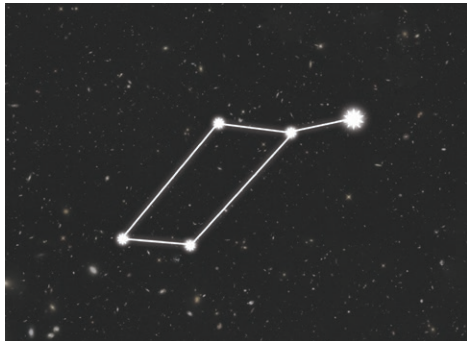

Lyra

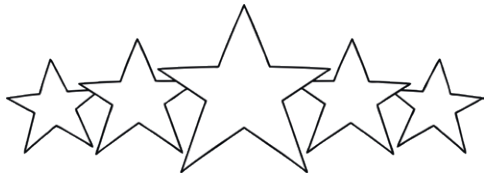

visit twinkl.com

Dot to Dot Star Constellations Challenge

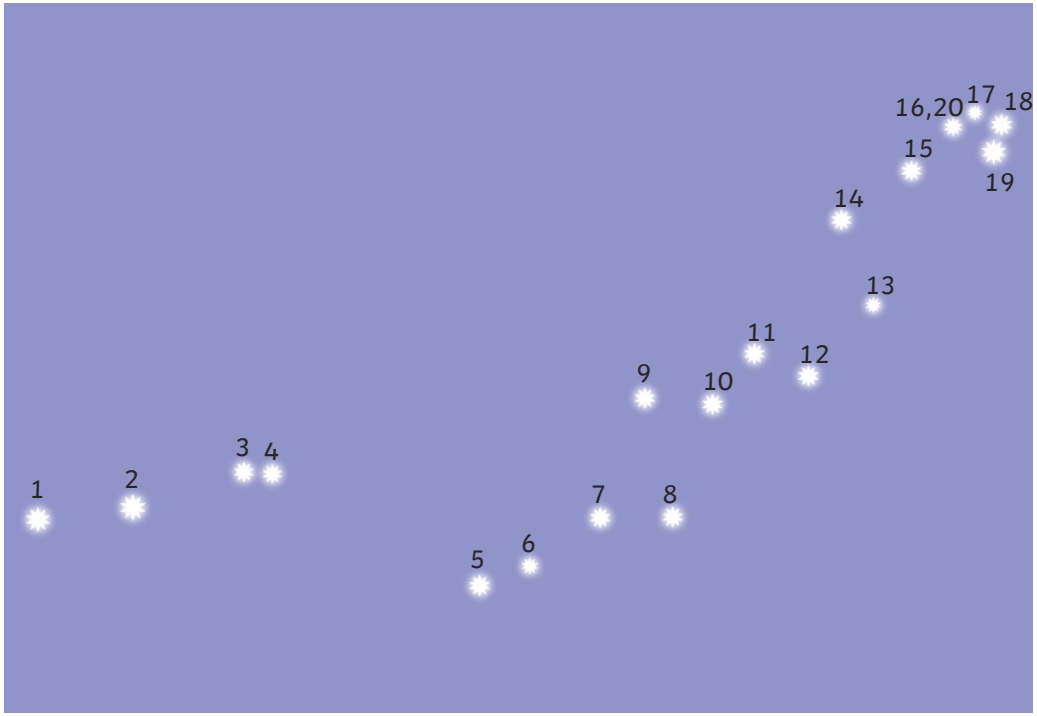

Can you join the stars together using straight lines to form a constellation? Use the numbers to help you.

Can you write the name of the constellation in the box provided?

Can you read the name of that constellation?

Can you circle the correct constellation?

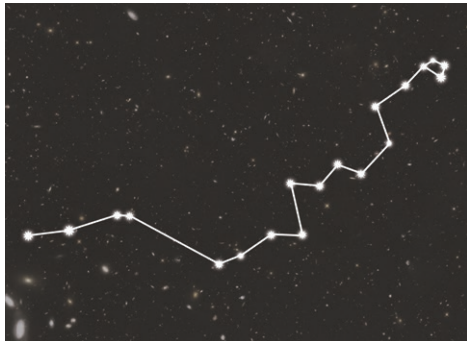

Hydra

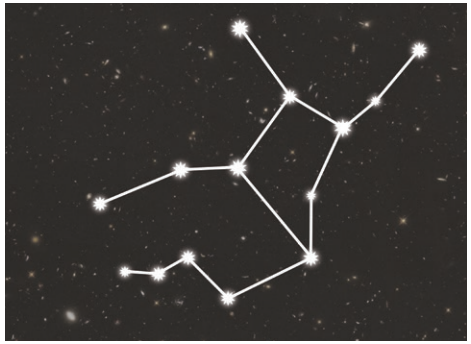

Virgo

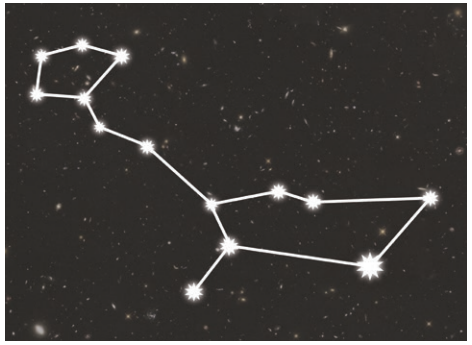

Cetus

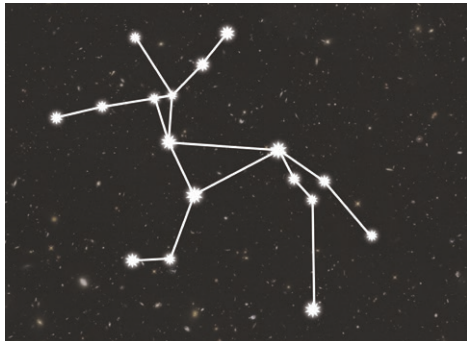

Centaurus

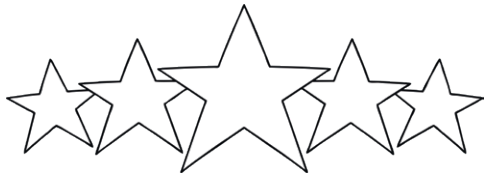

visit twinkl.com

Dot to Dot Star Constellations Challenge

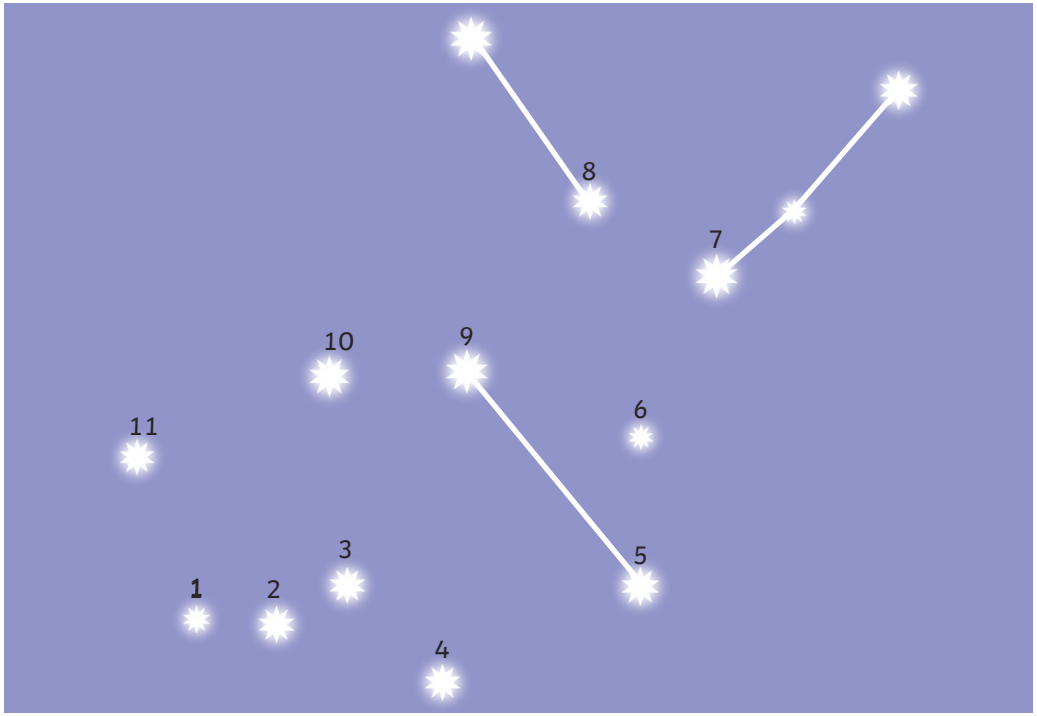

Can you join the stars together using straight lines to form a constellation? Use the numbers to help you.

Can you write the name of the constellation in the box provided?

Can you read the name of that constellation?

Can you circle the correct constellation?

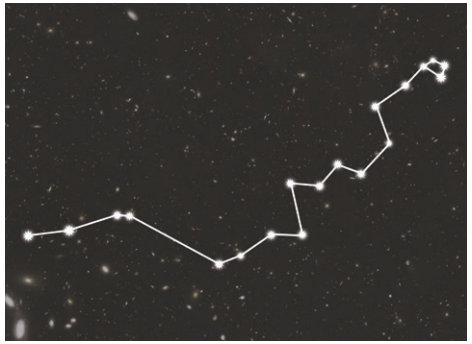

Hydra

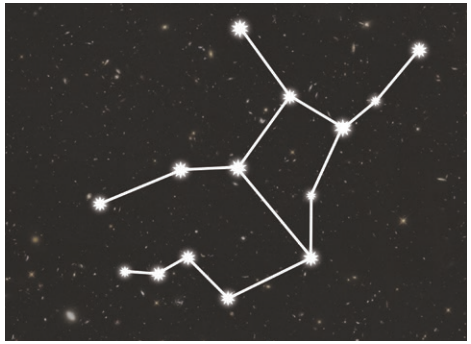

Virgo

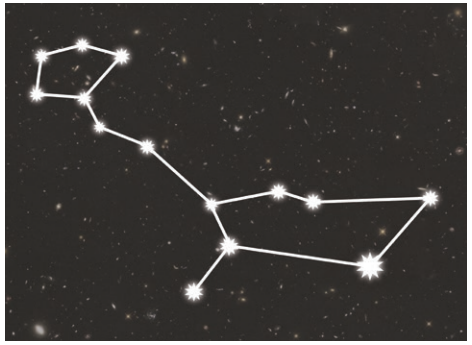

Cetus

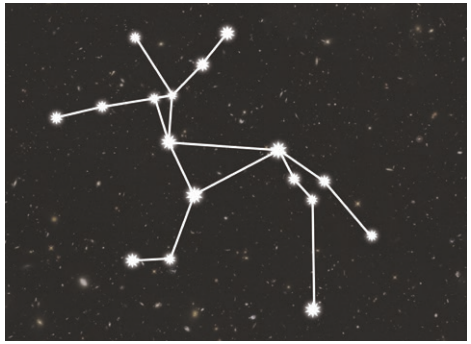

Centaurus

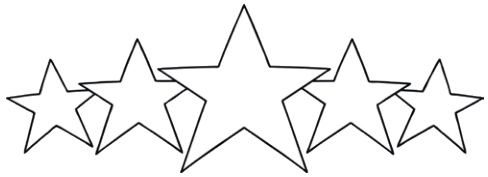

visit twinkl.com

Dot to Dot Star Constellations Challenge

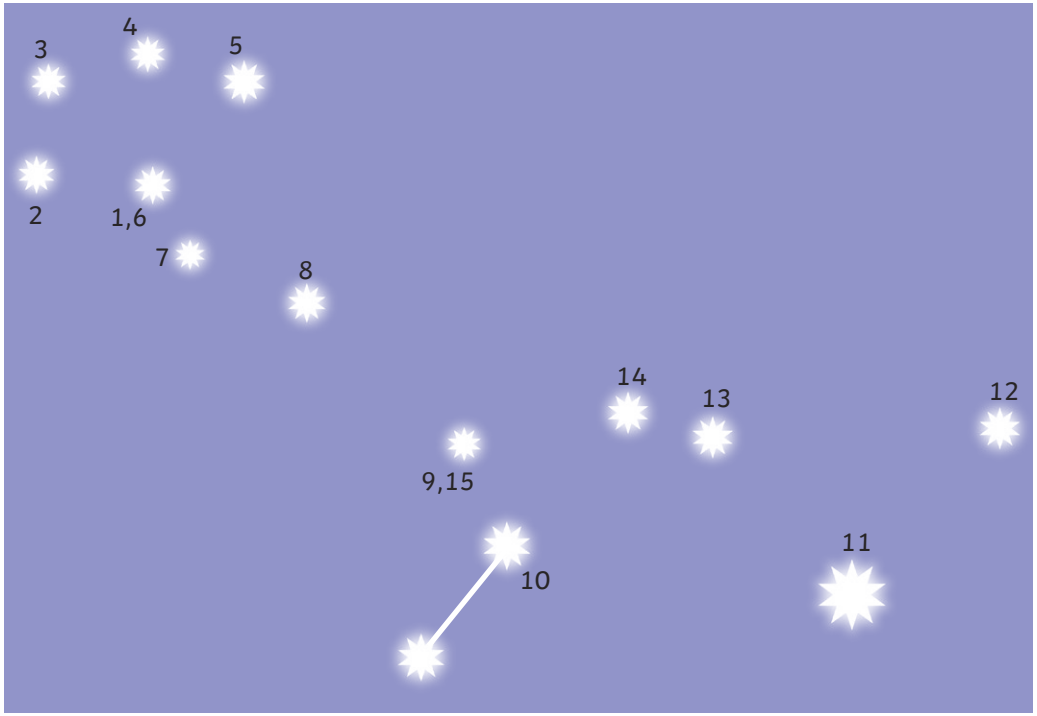

Can you join the stars together using straight lines to form a constellation? Use the numbers to help you.

Can you write the name of the constellation in the box provided?

Can you read the name of that constellation?

Can you circle the correct constellation?

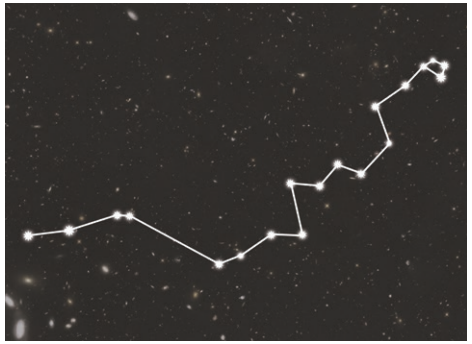

Hydra

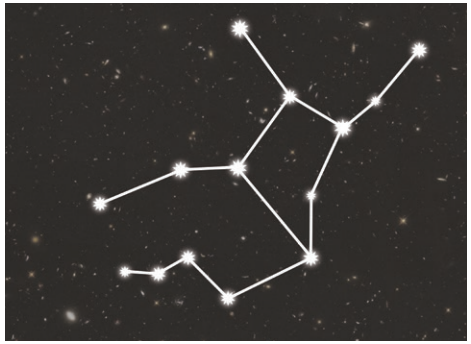

Virgo

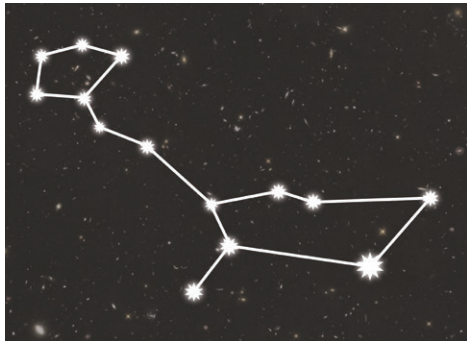

Cetus

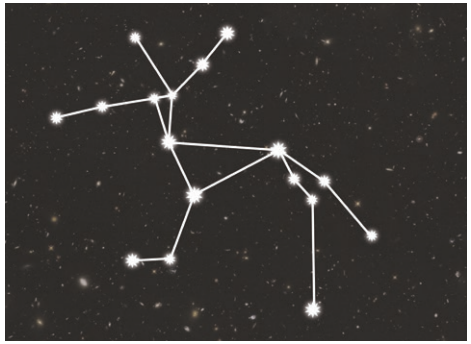

Centaurus

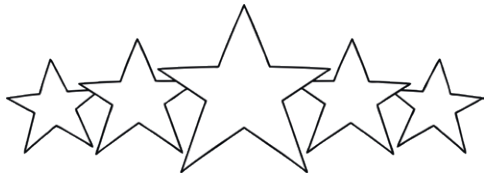

visit twinkl.com

Dot to Dot Star Constellations Challenge

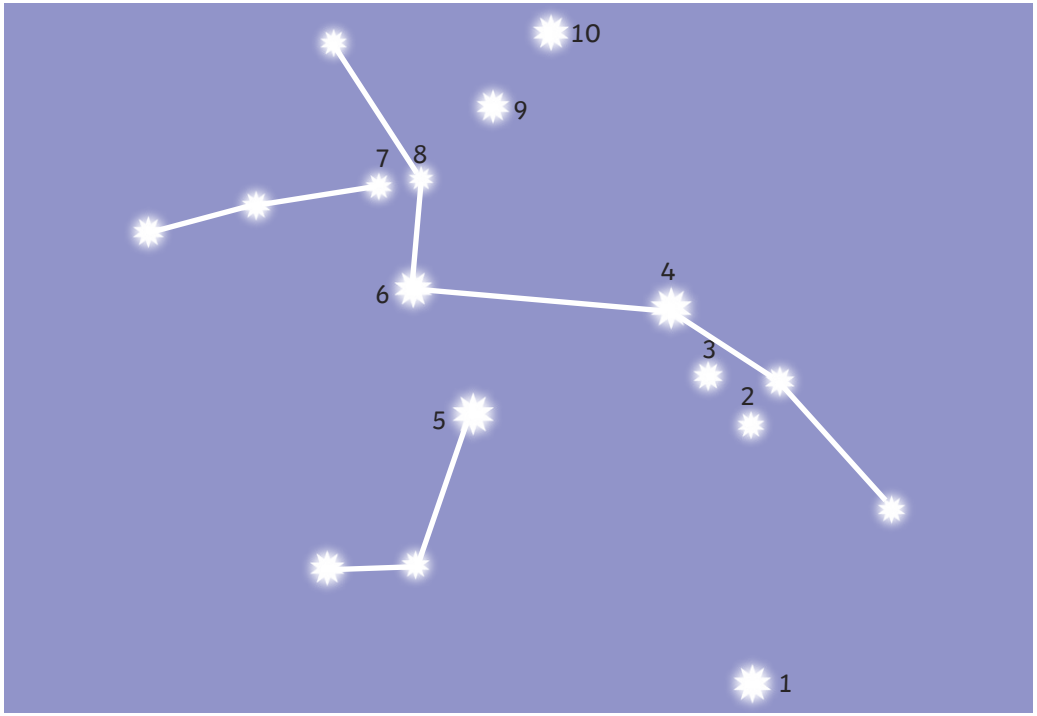

Can you join the stars together using straight lines to form a constellation? Use the numbers to help you.

Can you write the name of the constellation in the box provided?

Can you read the name of that constellation?

Can you circle the correct constellation?

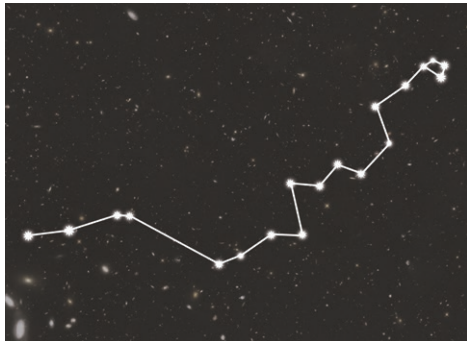

Hydra

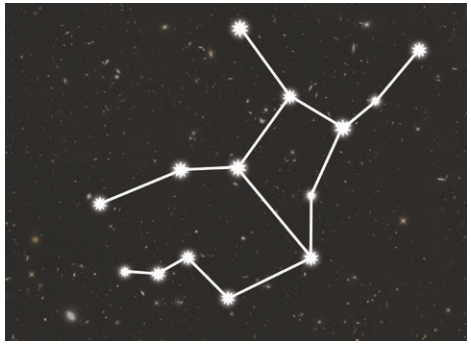

Virgo

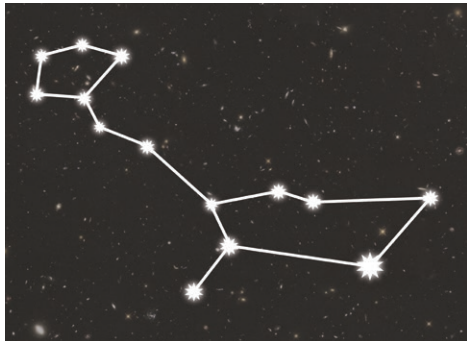

Cetus

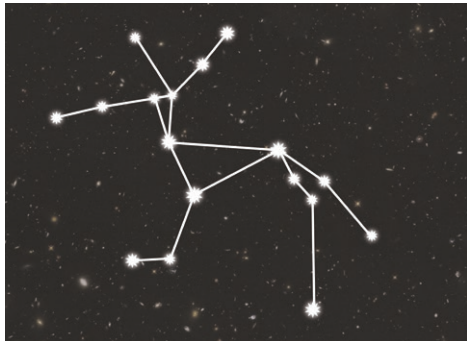

Centaurus

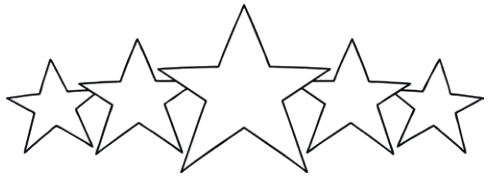

visit twinkl.com

Dot to Dot Star Constellations Challenge

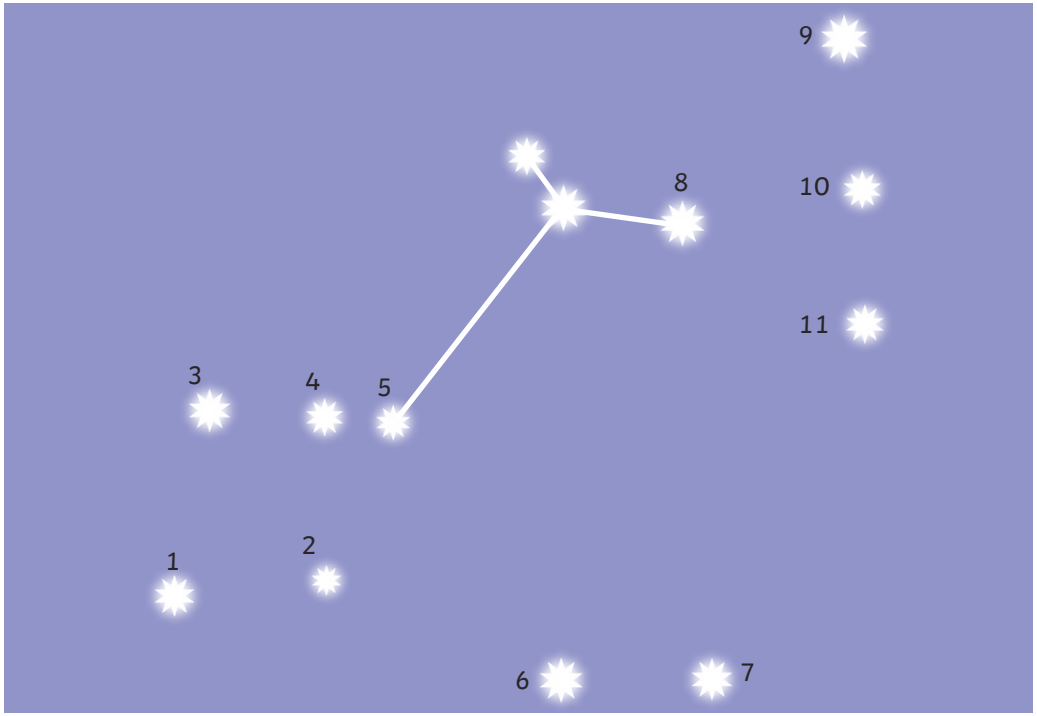

Can you join the stars together using straight lines to form a constellation? Use the numbers to help you.

Can you write the name of the constellation in the box provided?

Can you read the name of that constellation?

Can you circle the correct constellation?

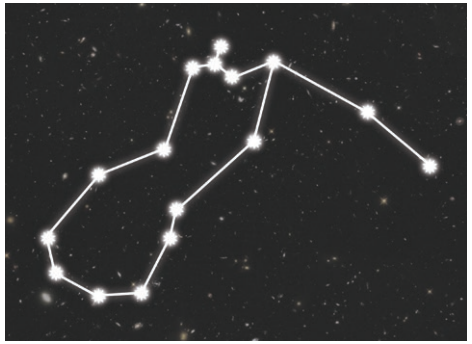

Aquarius

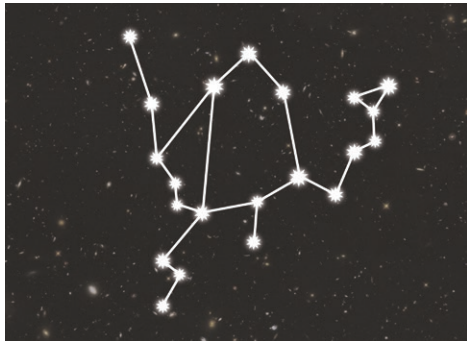

Ophiuchus

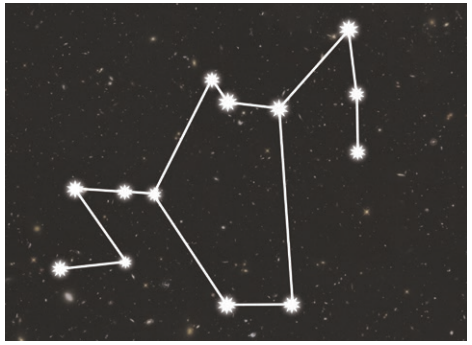

Phoenix

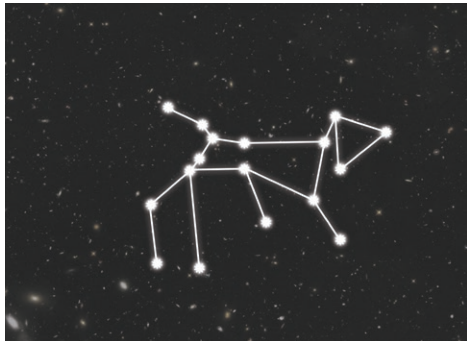

Canis Major

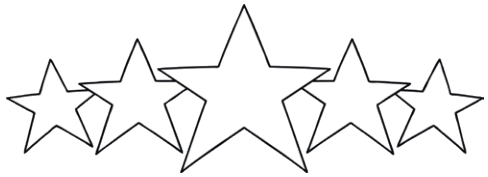

visit twinkl.com

Dot to Dot Star Constellations Challenge

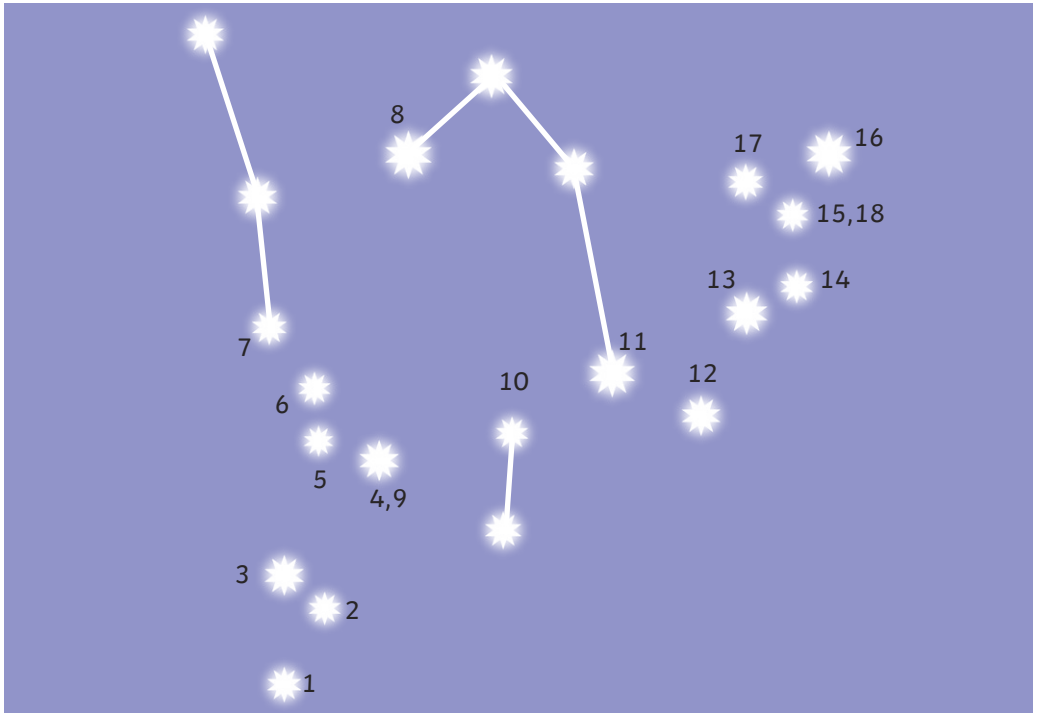

Can you join the stars together using straight lines to form a constellation? Use the numbers to help you.

Can you write the name of the constellation in the box provided?

Can you read the name of that constellation?

Can you circle the correct constellation?

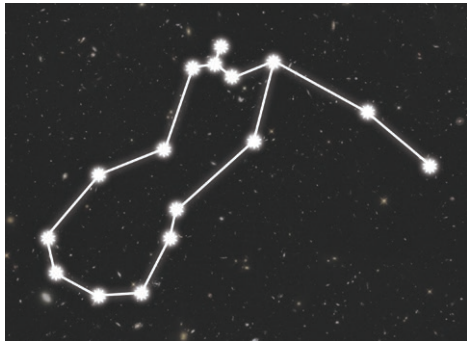

Aquarius

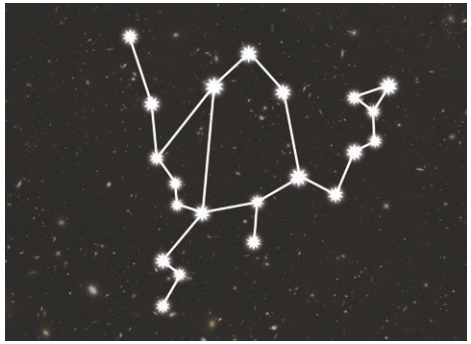

Ophiuchus

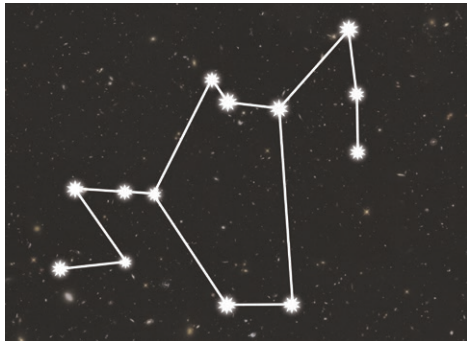

Phoenix

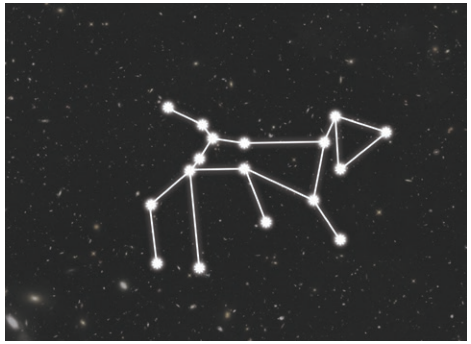

Canis Major

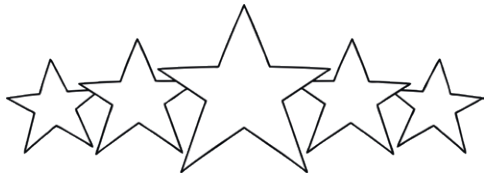

visit twinkl.com